Lenses

Read from **Lesson 5** of the **Refraction and Lenses chapter** at **The Physics Classroom:**

http://www.physicsclassroom.com/Class/refrn/u14l5a.html
http://www.physicsclassroom.com/Class/refrn/u14l5b.html
http://www.physicsclassroom.com/Class/refrn/u14l5c.html

MOP Connection: Refraction and Lenses: sublevel 7

1. Converging lenses are _____ at the center and _____ at the edges.
   a. thickest, thinnest b. thinnest, thickest
2. Diverging lenses are _____ at the center and _____ at the edges.
   a. thickest, thinnest b. thinnest, thickest

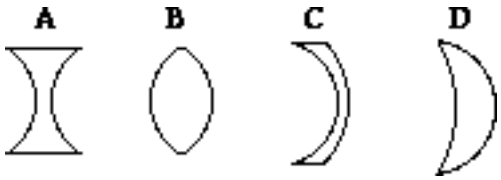

Consider the diagram at the right in answering the next two questions.

3. List the letters of all the converging lenses.
4. List the letters of all the diverging lenses.

5.

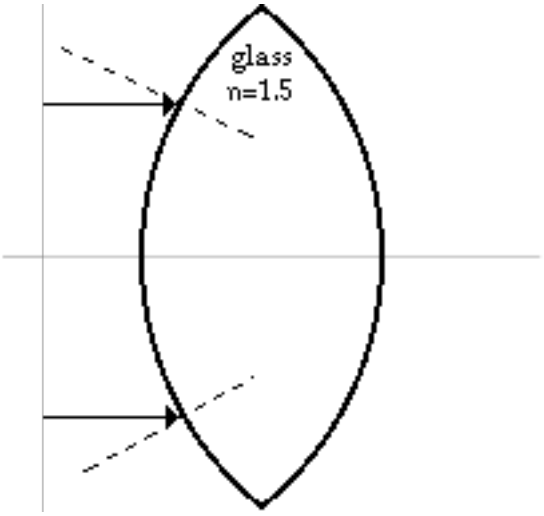

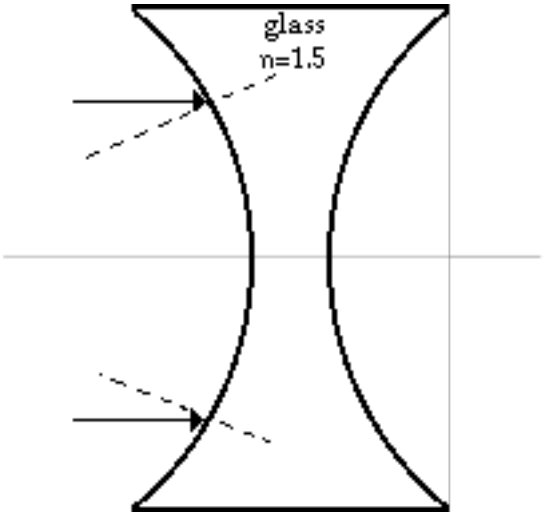

Use refraction principles to sketch an approximate path of light as it enters and exits the lens. Think FST and SFA. Trace the path of the rays into, through and out of the lens. Repeat the procedure for the light rays exiting the lens and trace the emerging light rays. Place arrowheads on all light rays.

6. Explain why lenses (like the one on the left above) are called "converging" lenses.

7. Converging lenses will have _____ (positive, negative) focal lengths. Diverging lenses will have _____ (positive, negative) focal lengths.

© The Physics Classroom, 2020

8.

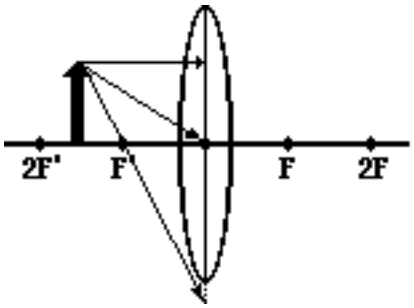

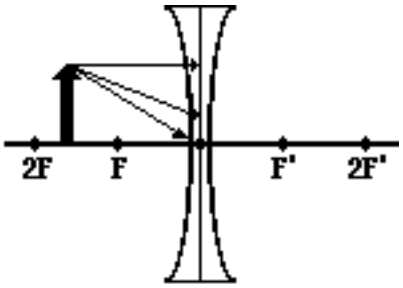

The diagram below shows an *arrow object* positioned in front of a converging and a diverging lens. Three incident rays are shown. Construct the corresponding refracted rays. Show arrowheads.

9. State the three *rules of refraction* for converging lenses:

#1: _____

_____

#2: _____

_____

#3: _____

_____

10. State the three *rules of refraction* for diverging lenses:

#1: _____

_____

#2: _____

_____

#3: _____

_____

11.

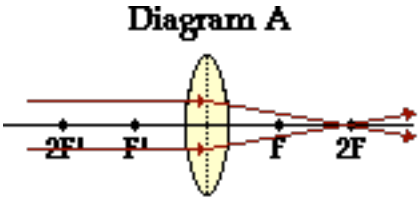

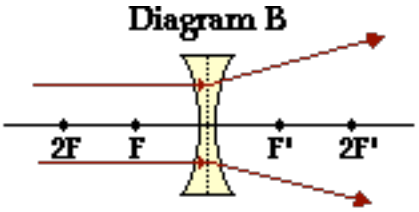

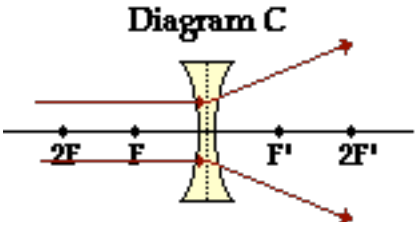

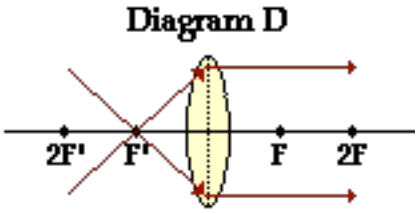

The diagrams below depict the refraction of light through various lenses. List the diagrams that show the proper refraction of light. _____ For those which show the improper refraction of light, either correct the diagrams by showing the proper refracted rays or explain what is wrong with the refracted rays.