Electric Field Lines

Read from **Lesson 4** of the **Static Electricity chapter** at **The Physics Classroom:**

http://www.physicsclassroom.com/Class/estatics/u8l4c.html
http://www.physicsclassroom.com/Class/estatics/u8l4d.html

MOP Connection: Static Electricity: sublevel 12

1. Electric field lines begin on _____ (+, -) charges or at infinity and terminate on _____ (-, +) charges or infinity. The number of lines that emanate from a charge or approach a charge depends upon _____. At locations where a line meets the surface of a charge, the lines are drawn in a _____ (tangent, radial) direction. The strength of the electric field is _____ (smallest, greatest) wherever the lines are closest together.

2. Use your understanding of electric field lines to identify the charges on the objects in the following configurations.

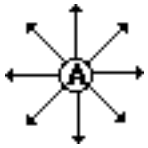

A: + or -

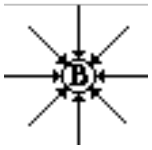

B: + or -

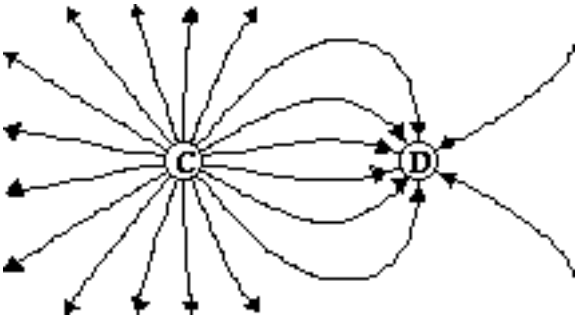

C: + or - D: + or -

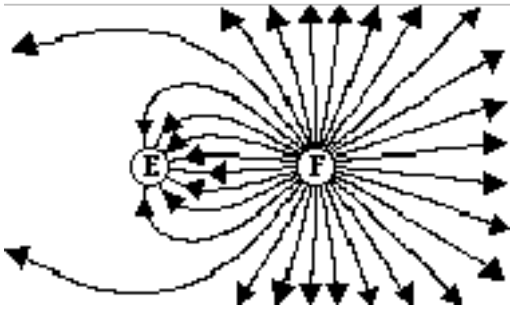

E: + or - F: + or -

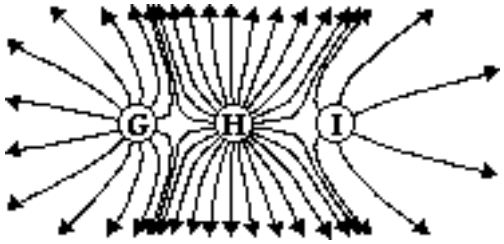

G: + or - H: + or - I: + or -

3. Observe the electric field lines below for various configurations. Rank the objects according to which has the greatest magnitude of electric charge, beginning with the smallest charge.

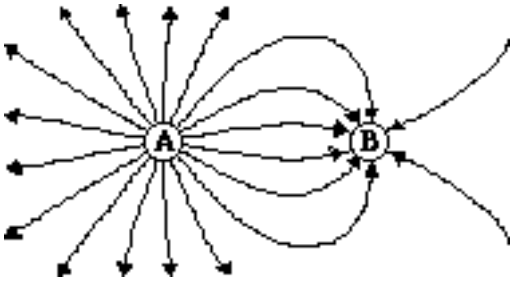

Ranking: _____ < _____

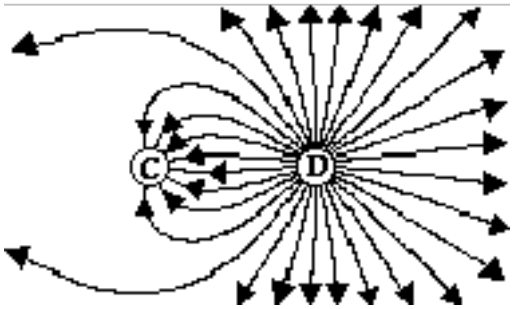

Ranking: _____ < _____

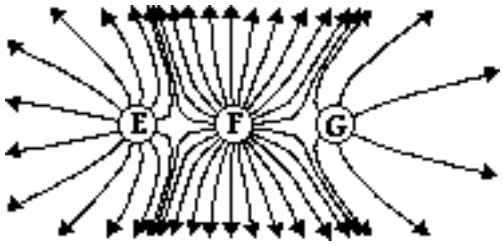

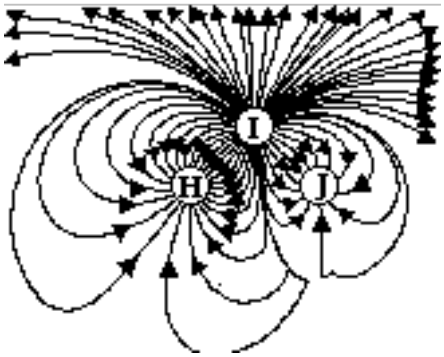

Ranking: _____ < _____ < _____ Ranking: _____ < _____ < _____

4.

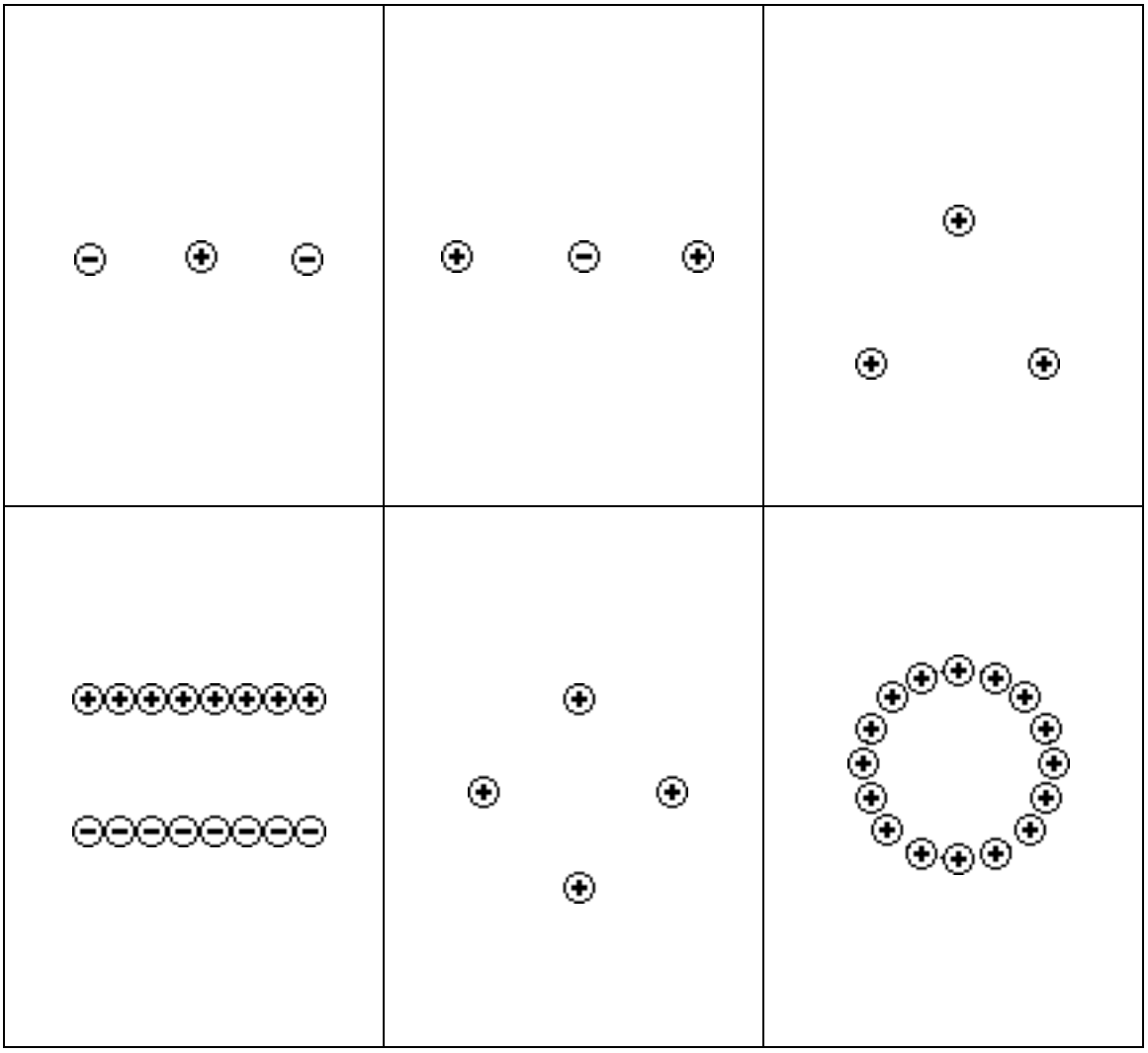

Draw the electric field lines for the following configurations of charges. Place arrows upon your electric field lines.